Diagrammatic Test 2

Solutions Booklet

Instructions

This diagrammatic reasoning test comprises **20 questions**. You will have **18 minutes** in which to correctly answer as many as you can.

Each question contains a process with an input diagram, one or more 'operators', and an output diagram. The effect of the operators is described in the key to each question. Your task is to study the process and decide which of the options given best answers the question.

You will have to work quickly and accurately to perform well in this test. If you don't know the answer to a question, leave it and come back to it if you have time. You may click Back and Next during the test to review or skip questions.

You can submit your test at any time. If the time limit is up before you click submit the test will automatically be submitted with the answers you have selected. It is recommended to keep working until the time limit is up.

Try to find a time and place where you will not be interrupted during the test. **The test will start on the next page.**

AssessmentDay
Practice Aptitude Tests

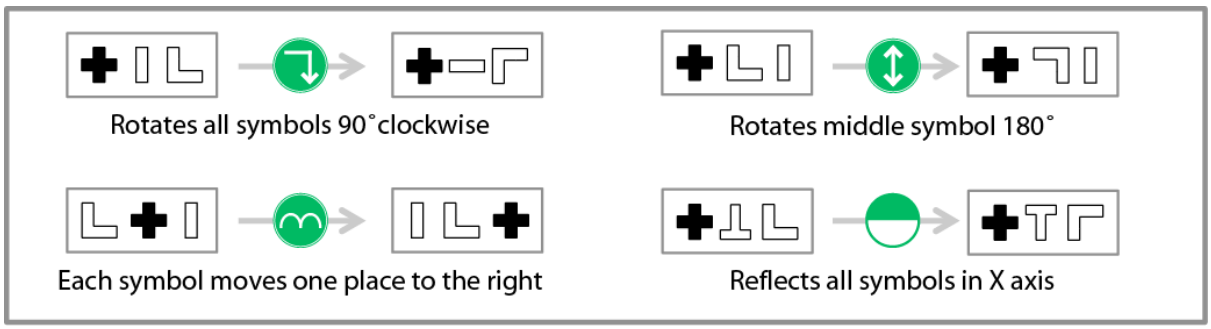

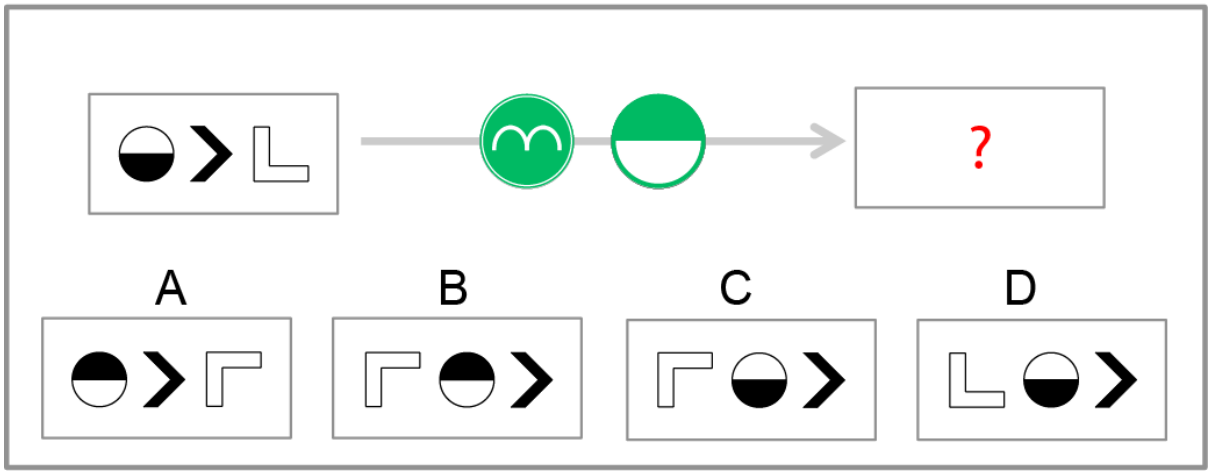

Q1 Which diagram replaces the question mark?

(A)
(B)
(C)
(D)

SOLUTION : B

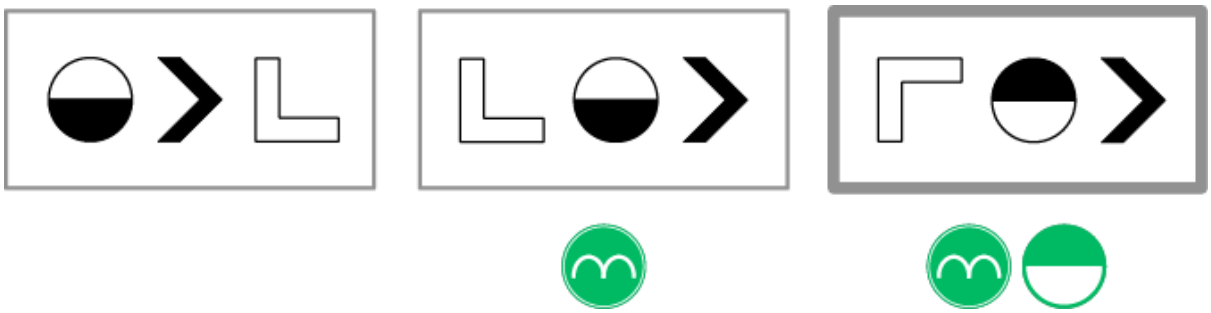

For personal use only. Unauthorised copying or distribution in printed, electronic, or any other form in whole or in part, is prohibited without prior written permission from AssessmentDay.
PROTECTED BY COPYSCAPE DO NOT COPY

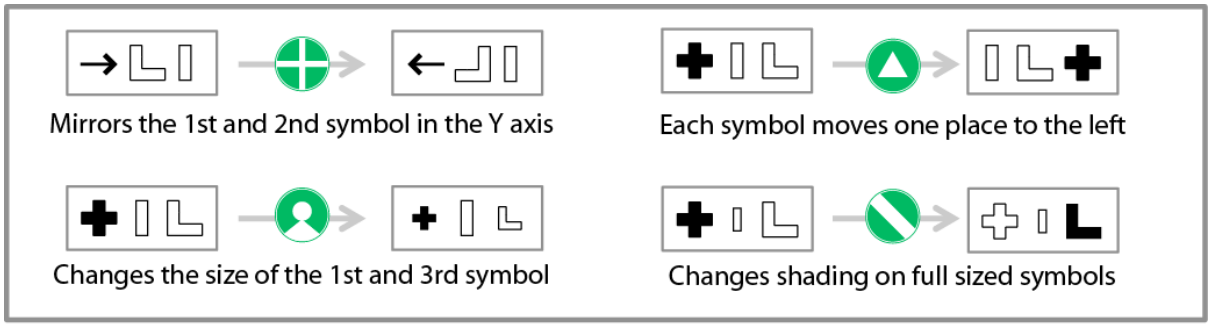

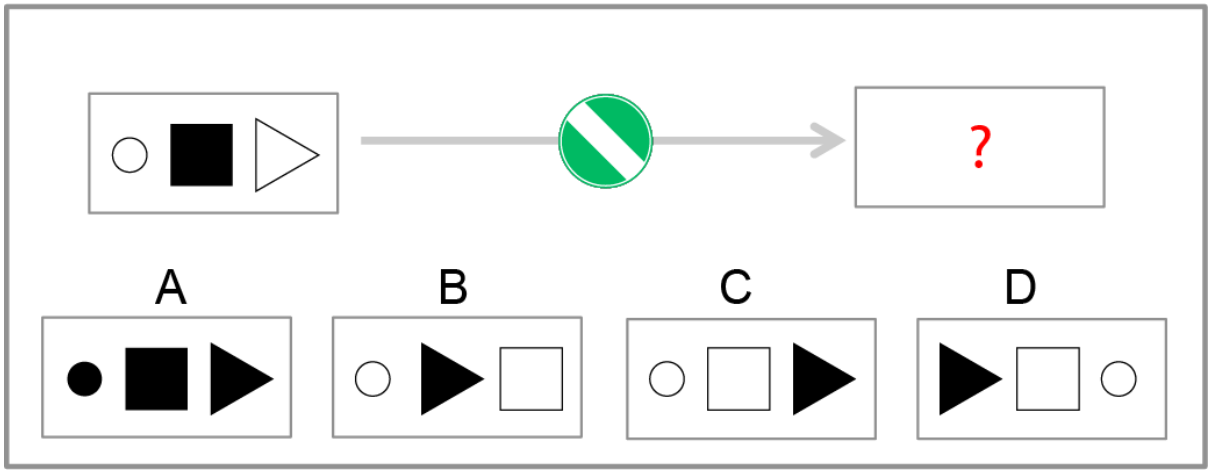

Q2 Which diagram replaces the question mark?

(A)
(B)
(C)
(D)

SOLUTION : C

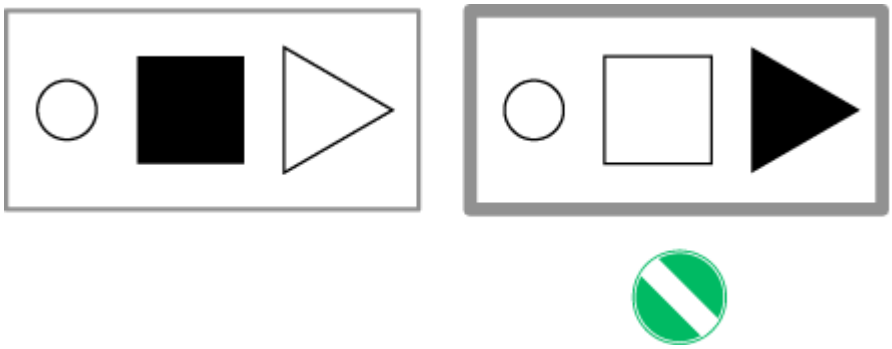

For personal use only. Unauthorised copying or distribution in printed, electronic, or any other form in whole or in part, is prohibited without prior written permission from AssessmentDay.
PROTECTED BY COPYSCAPE DO NOT COPY

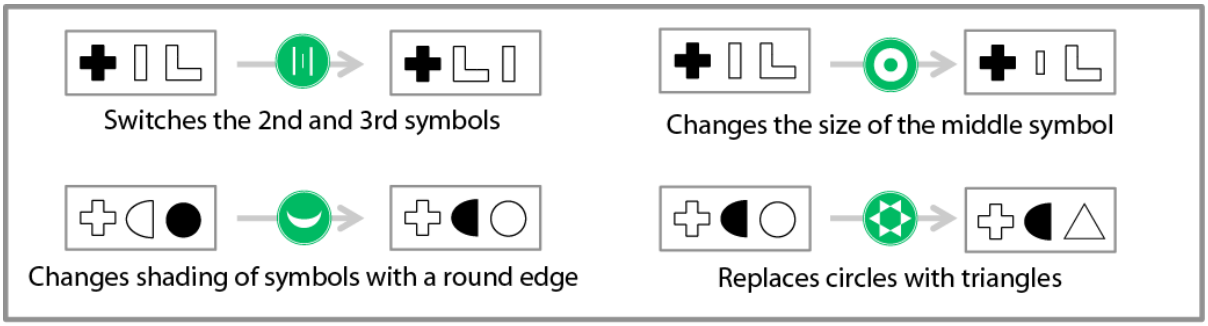

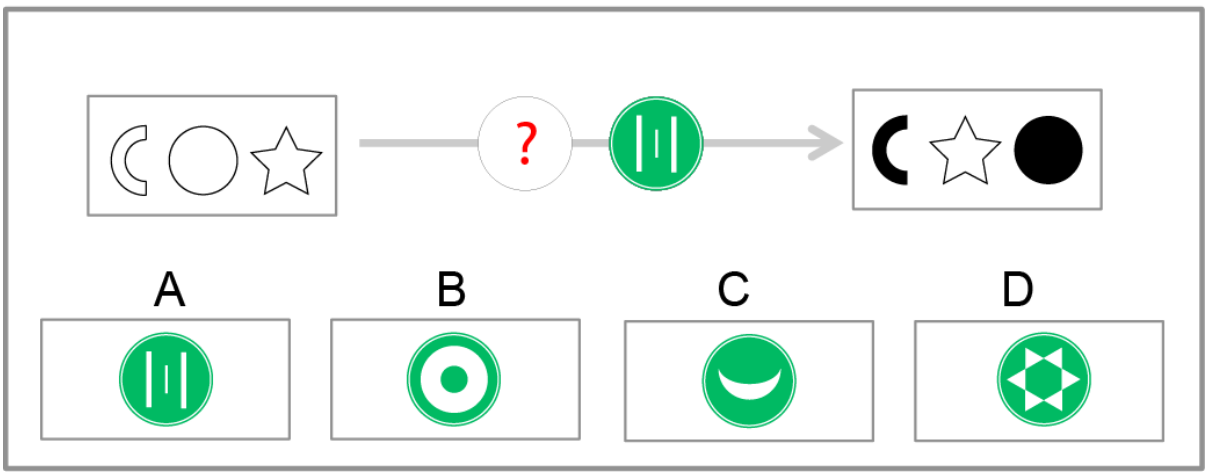

Q3 Which operator replaces the question mark?

(A)
(B)
(C)
(D)

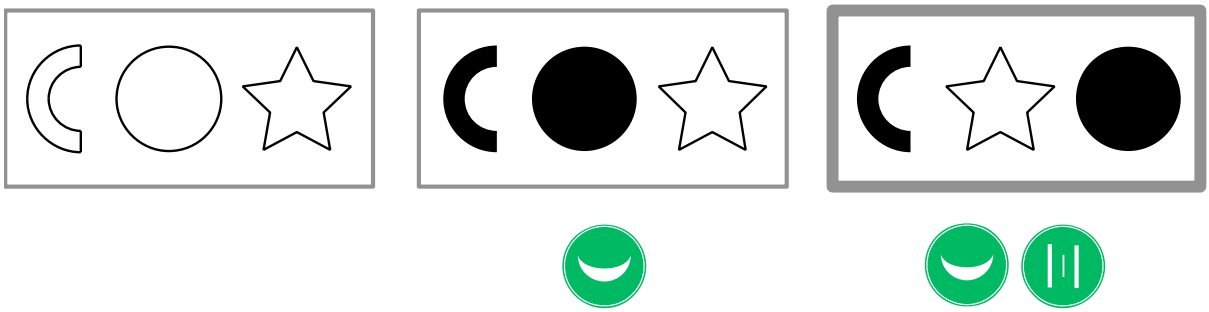

SOLUTION : C

For personal use only. Unauthorised copying or distribution in printed, electronic, or any other form in whole or in part, is prohibited without prior written permission from AssessmentDay.
PROTECTED BY COPYSCAPE DO NOT COPY

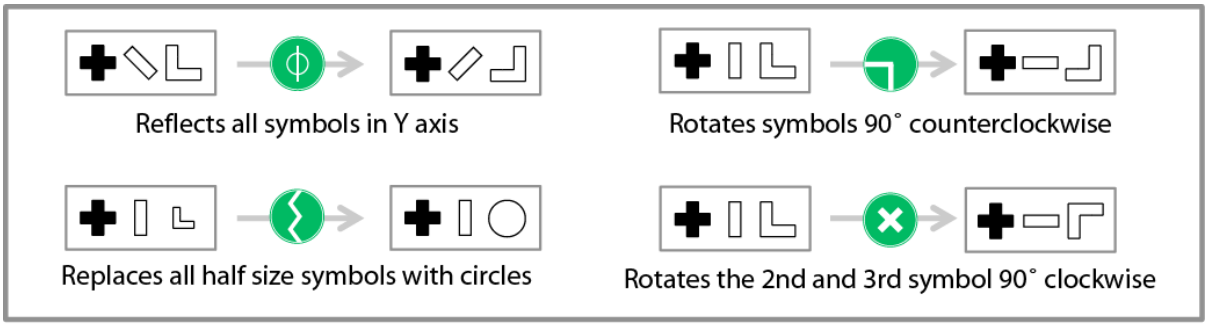

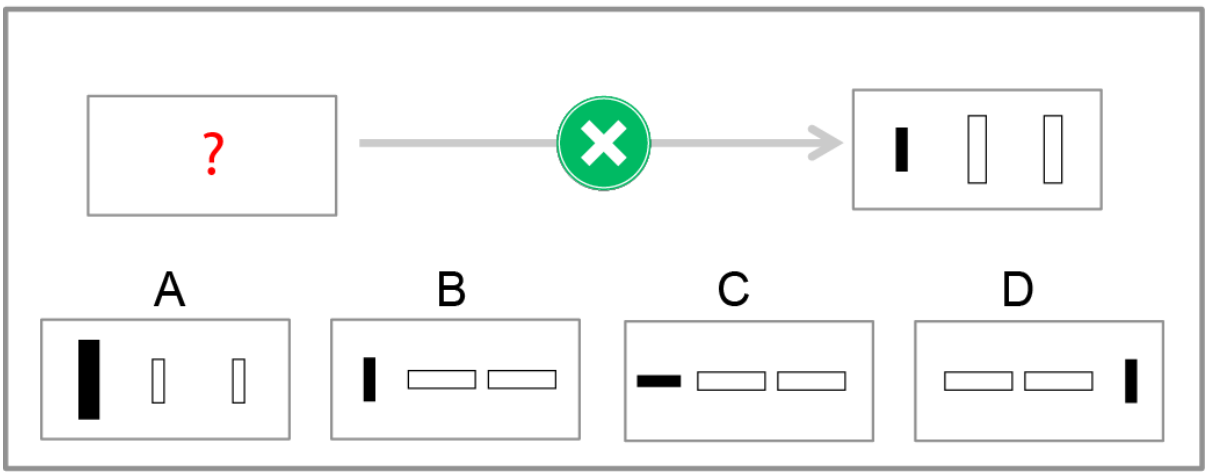

Q4 Which diagram replaces the question mark?

(A)
(B)
(C)
(D)

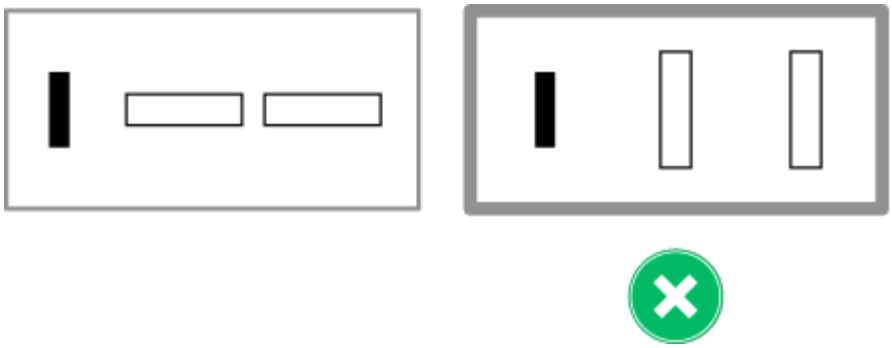

SOLUTION : B

For personal use only. Unauthorised copying or distribution in printed, electronic, or any other form in whole or in part, is prohibited without prior written permission from AssessmentDay.
PROTECTED BY COPYSCAPE DO NOT COPY

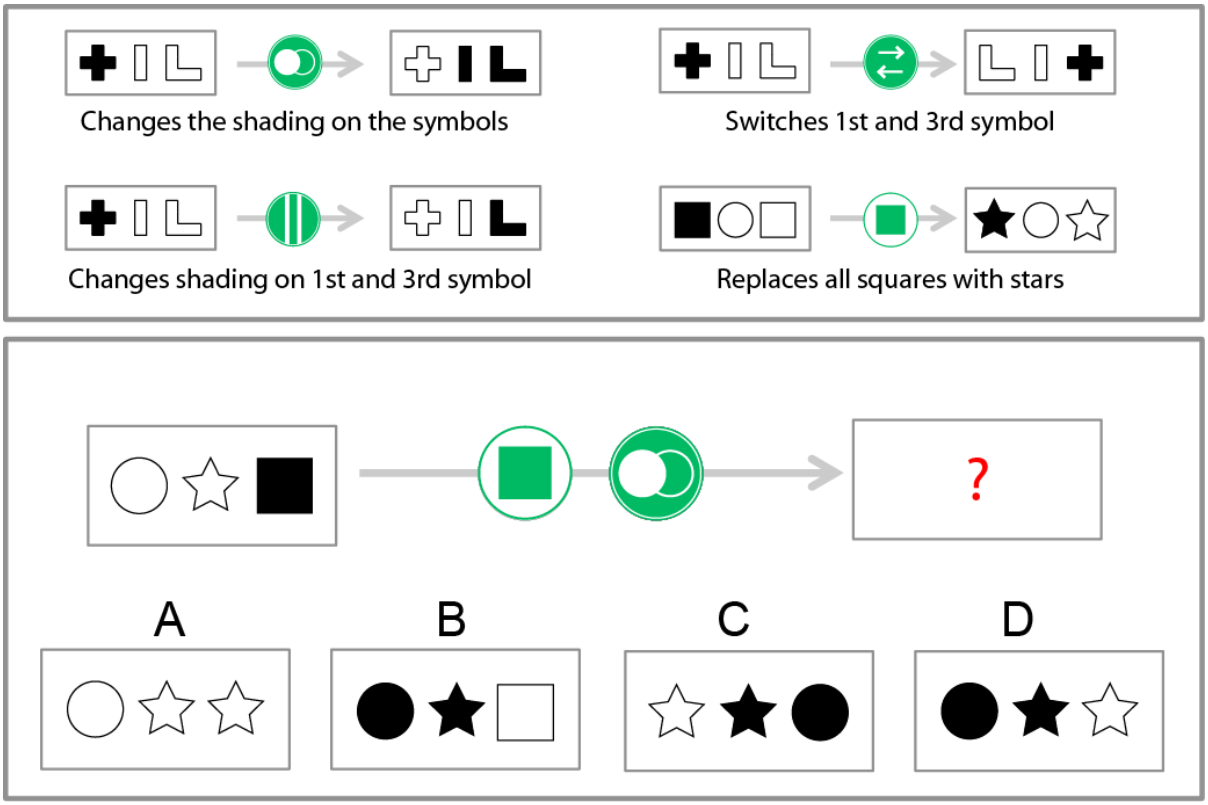

Q5 Which diagram replaces the question mark?

(A)
(B)
(C)
(D)

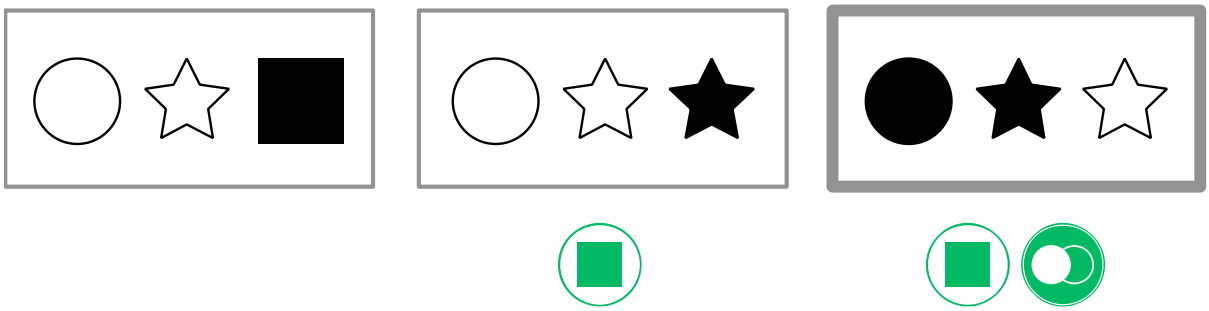

SOLUTION : D

For personal use only. Unauthorised copying or distribution in printed, electronic, or any other form in whole or in part, is prohibited without prior written permission from AssessmentDay.
PROTECTED BY COPYSCAPE DO NOT COPY

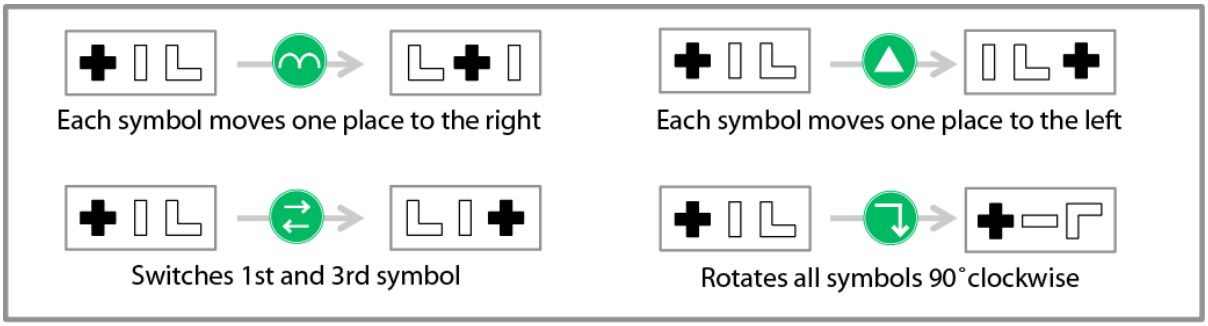

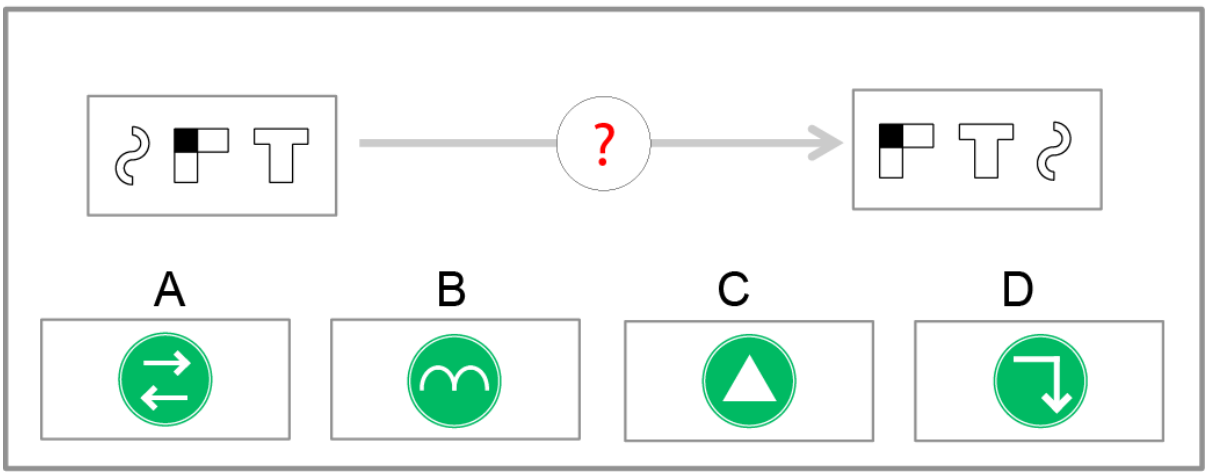

Q6 Which operator replaces the question mark?

(A)
(B)
(C)
(D)

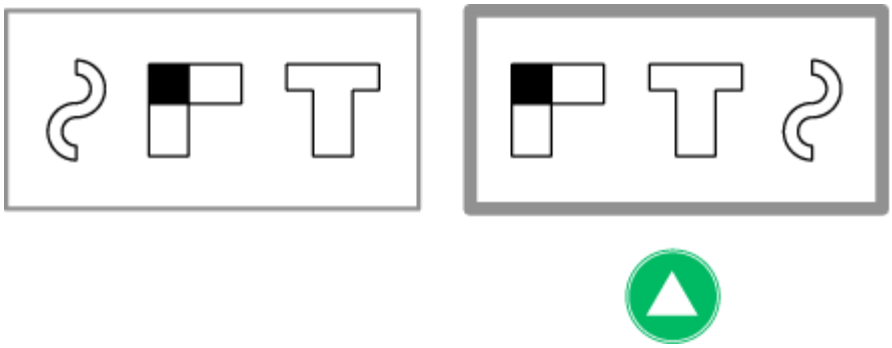

SOLUTION : C

For personal use only. Unauthorised copying or distribution in printed, electronic, or any other form in whole or in part, is prohibited without prior written permission from AssessmentDay.
PROTECTED BY COPYSCAPE DO NOT COPY

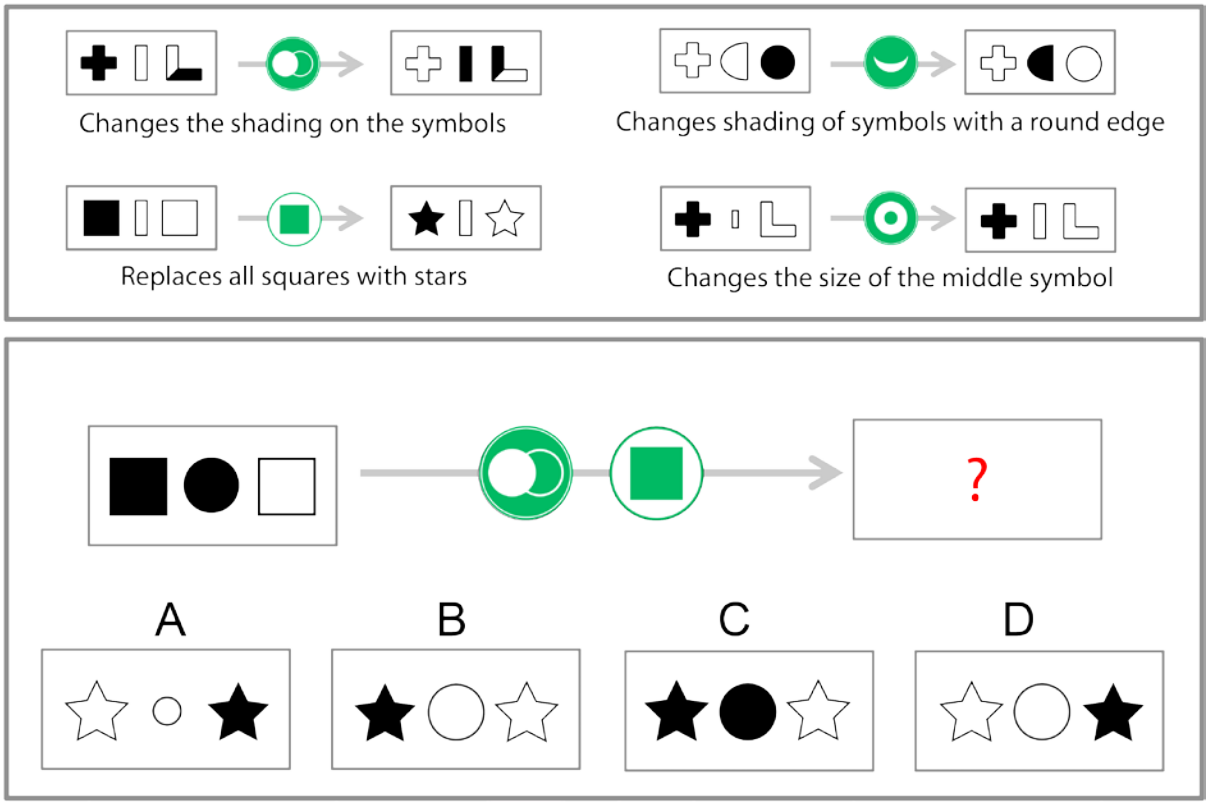

Q7 Which diagram replaces the question mark?

(A)
(B)
(C)
(D)

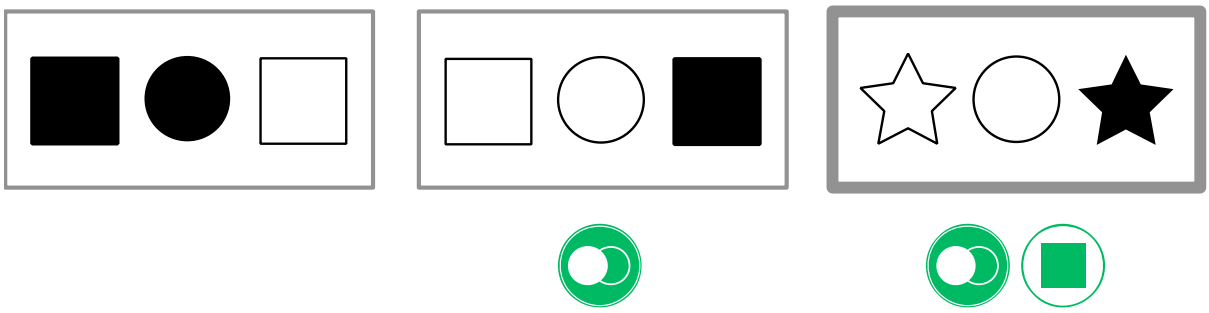

SOLUTION : D

For personal use only. Unauthorised copying or distribution in printed, electronic, or any other form in whole or in part, is prohibited without prior written permission from AssessmentDay.
PROTECTED BY COPYSCAPE DO NOT COPY

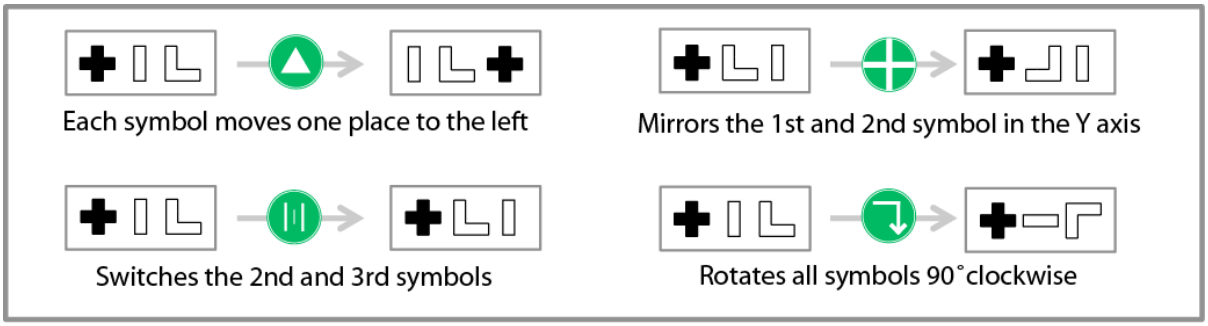

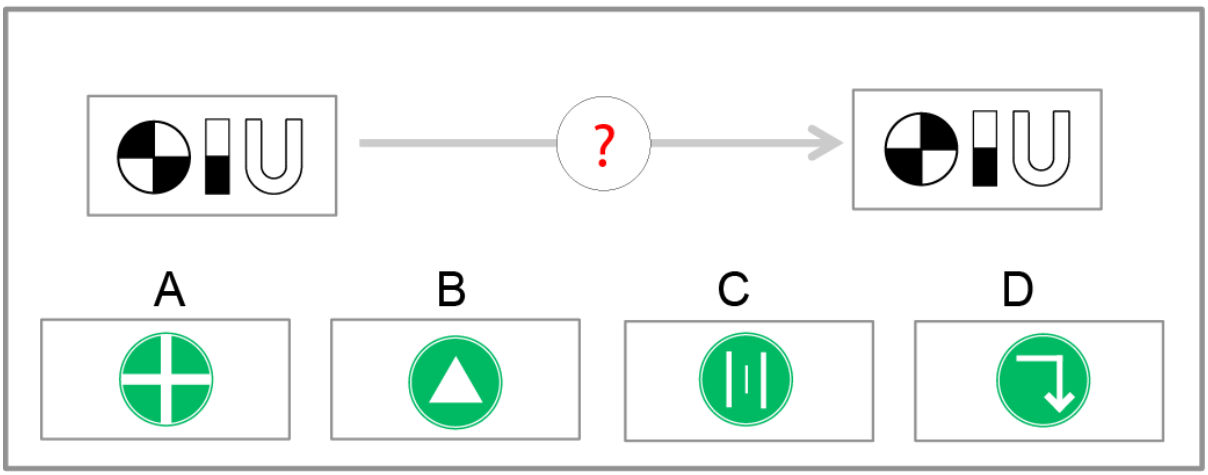

Q8 Which operator replaces the question mark?

(A)
(B)
(C)
(D)

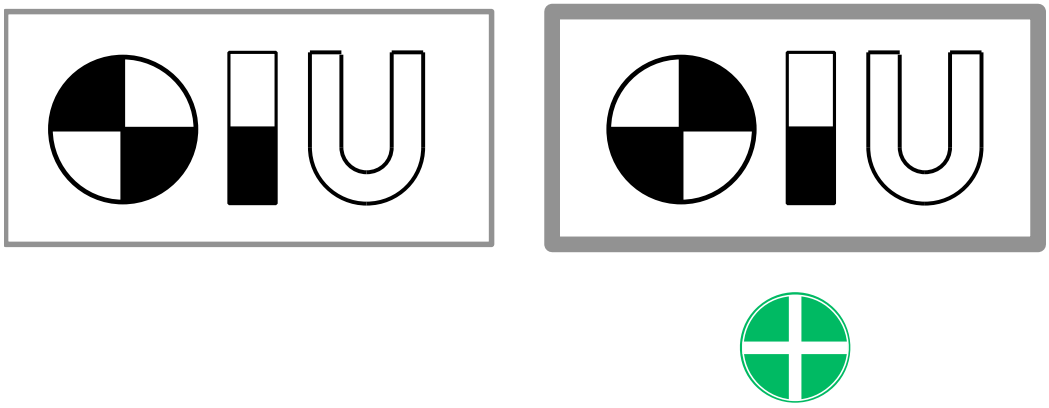

SOLUTION : A

For personal use only. Unauthorised copying or distribution in printed, electronic, or any other form in whole or in part, is prohibited without prior written permission from AssessmentDay.
PROTECTED BY COPYSCAPE DO NOT COPY

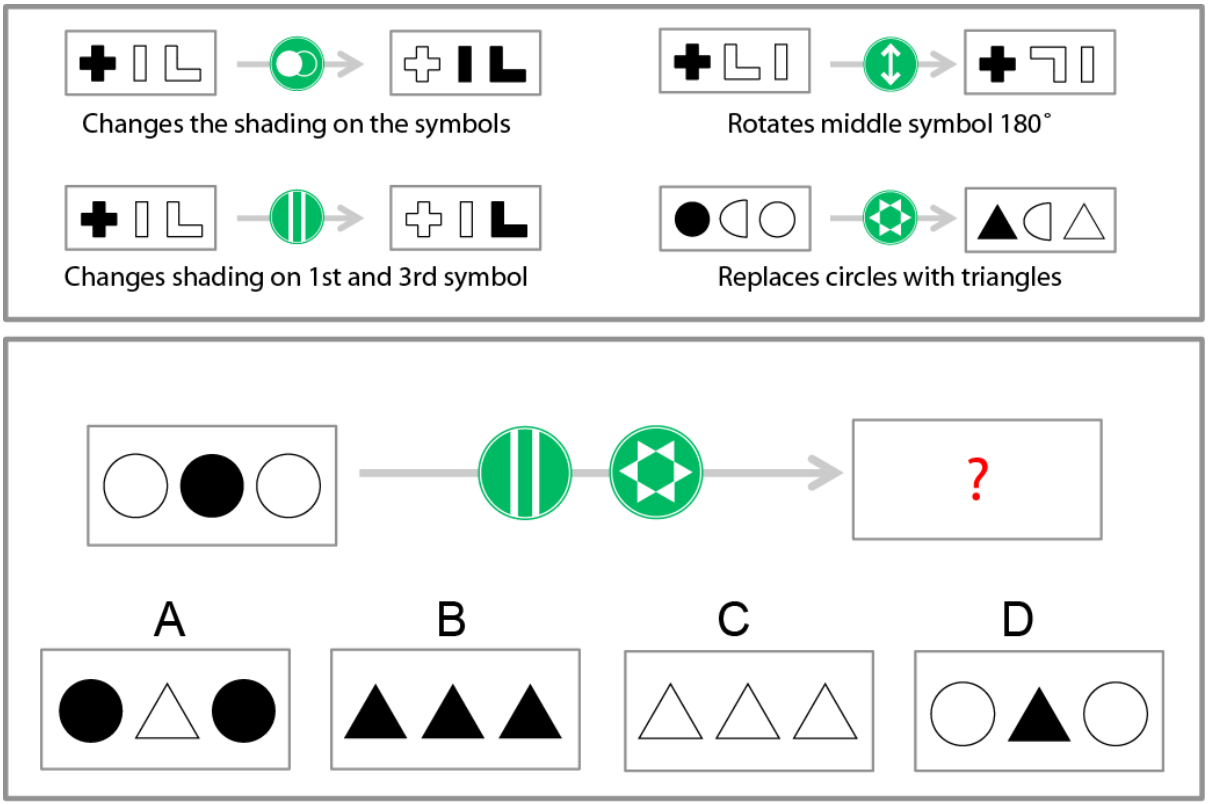

Q9

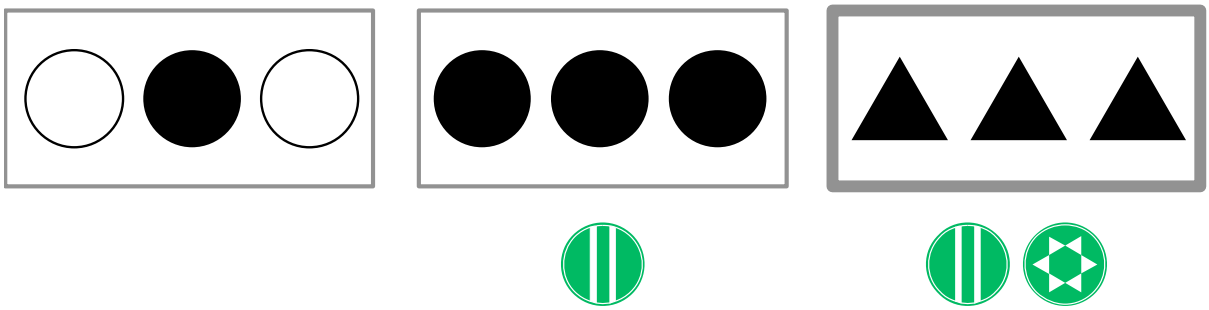

Which diagram replaces the question mark?

(A)
(B)
(C)
(D)

SOLUTION : B

For personal use only. Unauthorised copying or distribution in printed, electronic, or any other form in whole or in part, is prohibited without prior written permission from AssessmentDay.
PROTECTED BY COPYSCAPE DO NOT COPY

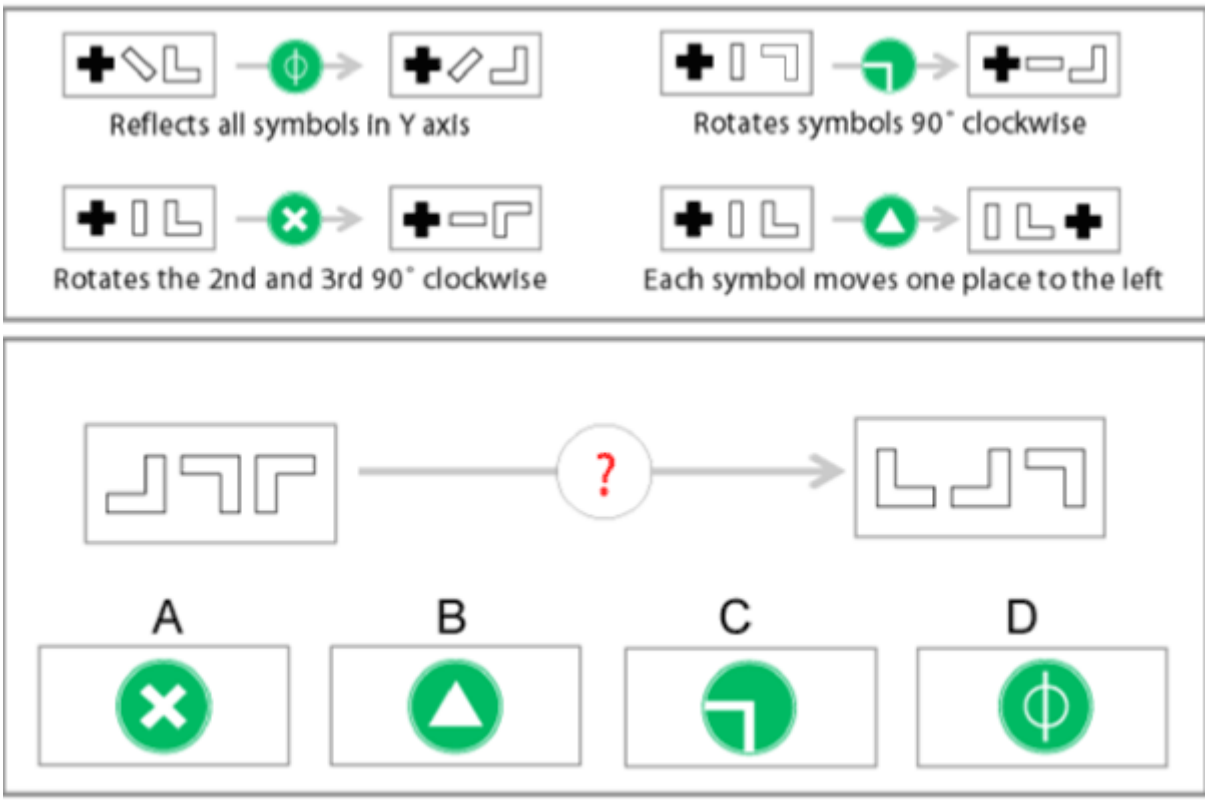

Q10

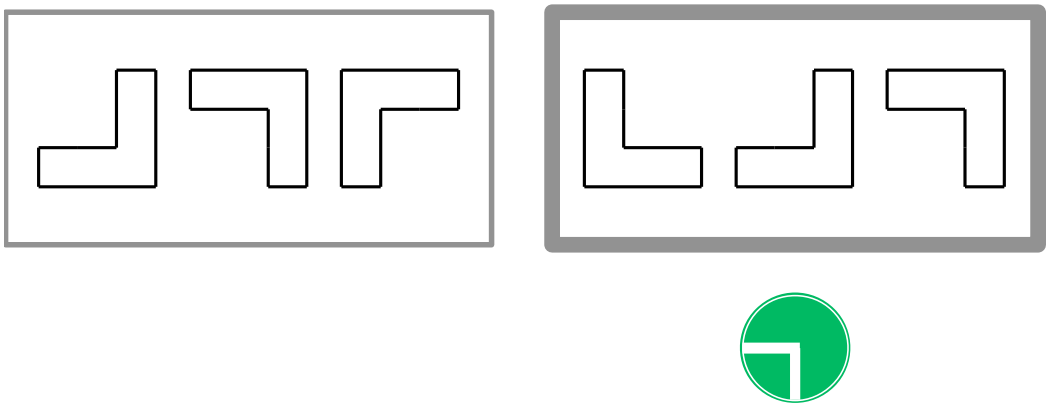

Which operator replaces the question mark?

(A)
(B)
(C)
(D)

SOLUTION : C

For personal use only. Unauthorised copying or distribution in printed, electronic, or any other form in whole or in part, is prohibited without prior written permission from AssessmentDay.
PROTECTED BY COPYSCAPE DO NOT COPY

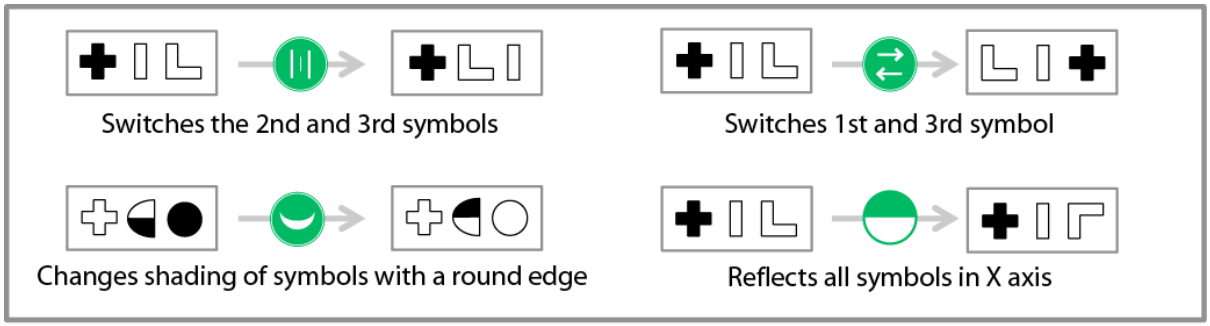

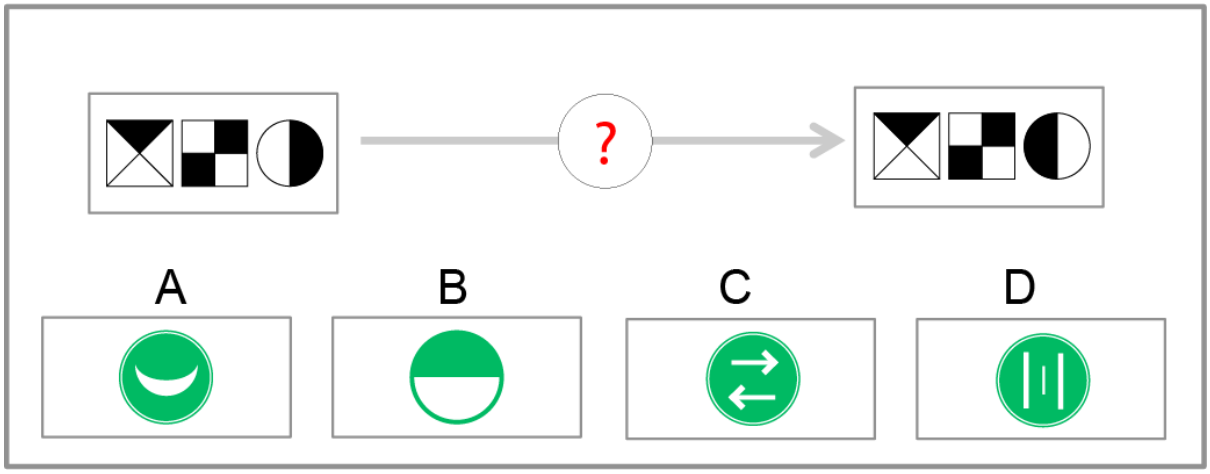

Q11

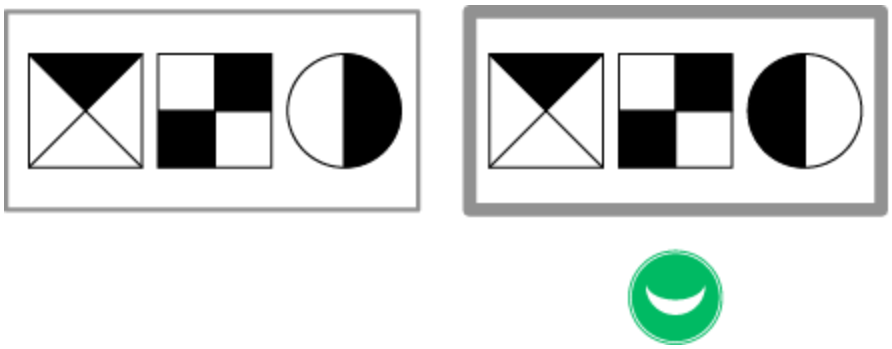

Which operator replaces the question mark?

(A)
(B)
(C)
(D)

SOLUTION : A

For personal use only. Unauthorised copying or distribution in printed, electronic, or any other form in whole or in part, is prohibited without prior written permission from AssessmentDay.
PROTECTED BY COPYSCAPE DO NOT COPY

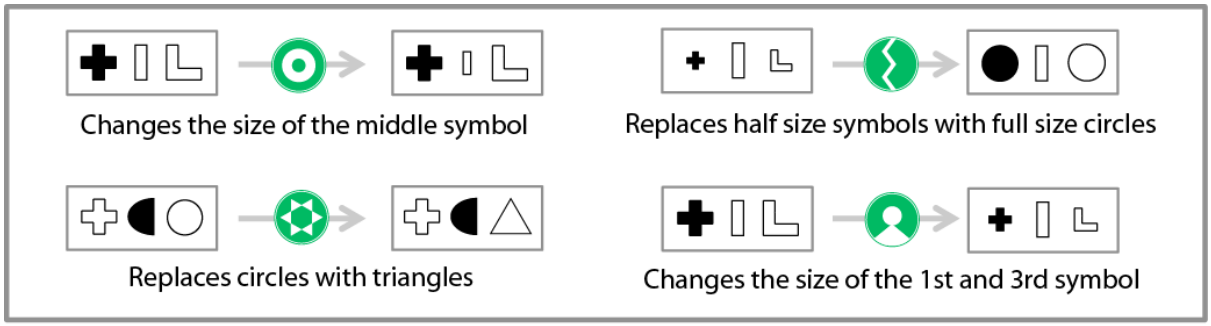

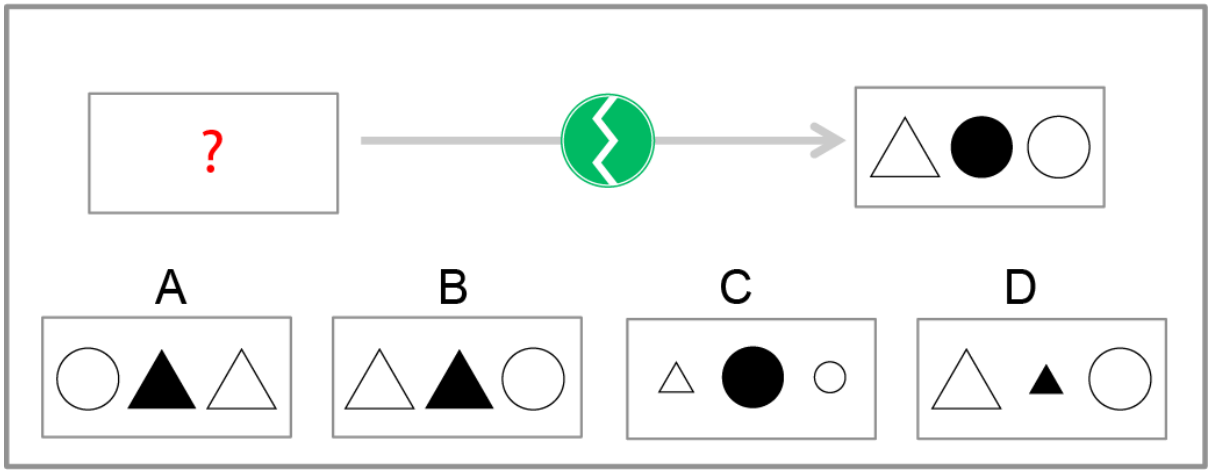

Q12

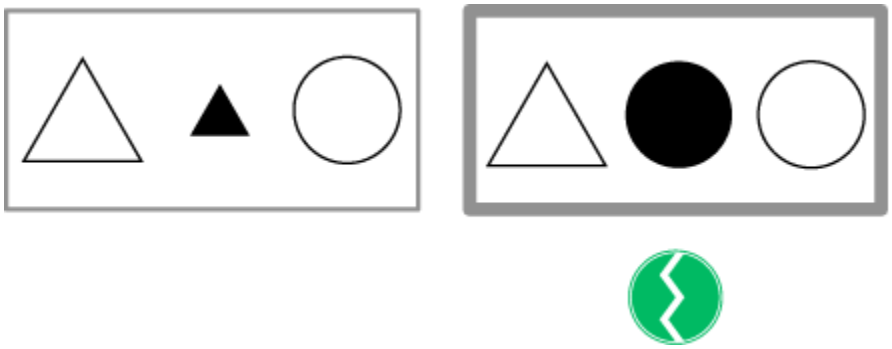

Which diagram replaces the question mark?

(A)
(B)
(C)
(D)

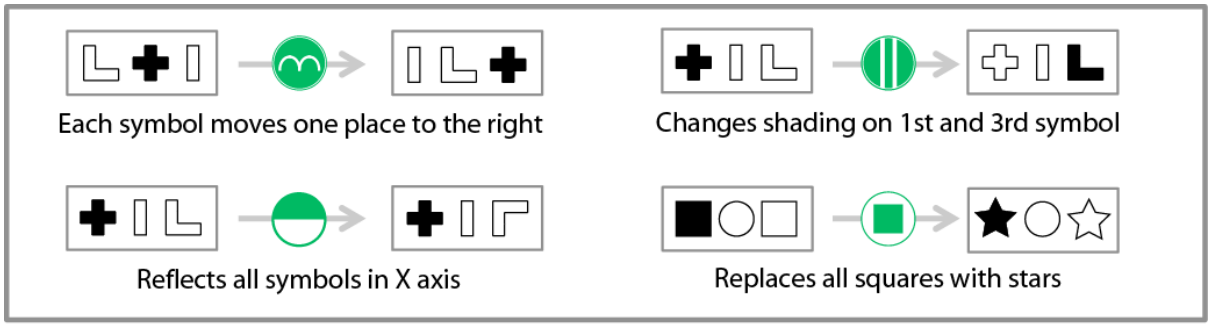

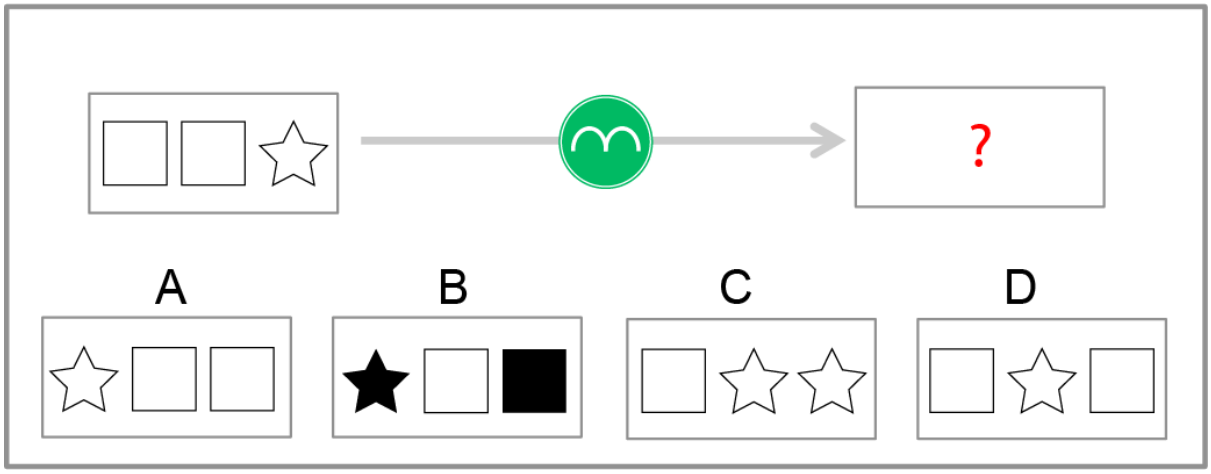

SOLUTION : D

For personal use only. Unauthorised copying or distribution in printed, electronic, or any other form in whole or in part, is prohibited without prior written permission from AssessmentDay.
PROTECTED BY COPYSCAPE DO NOT COPY

Q13

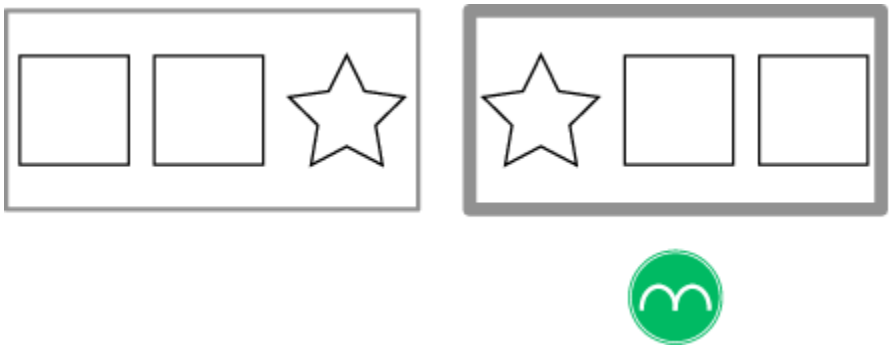

Which diagram replaces the question mark?

(A)
(B)
(C)
(D)

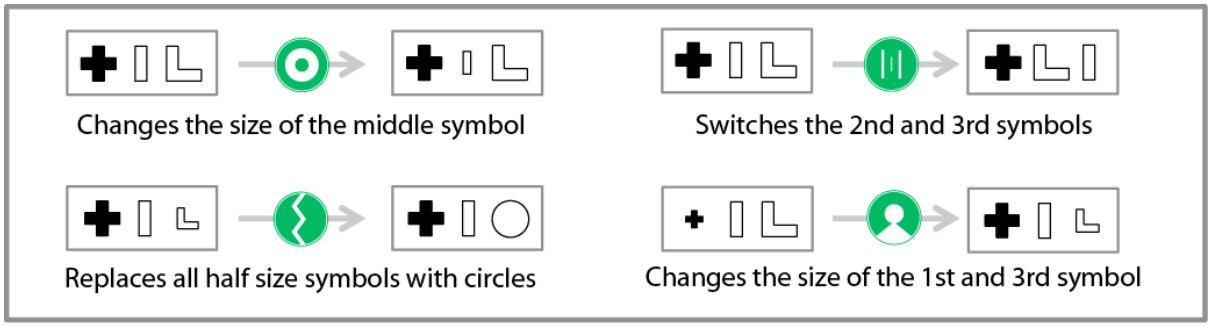

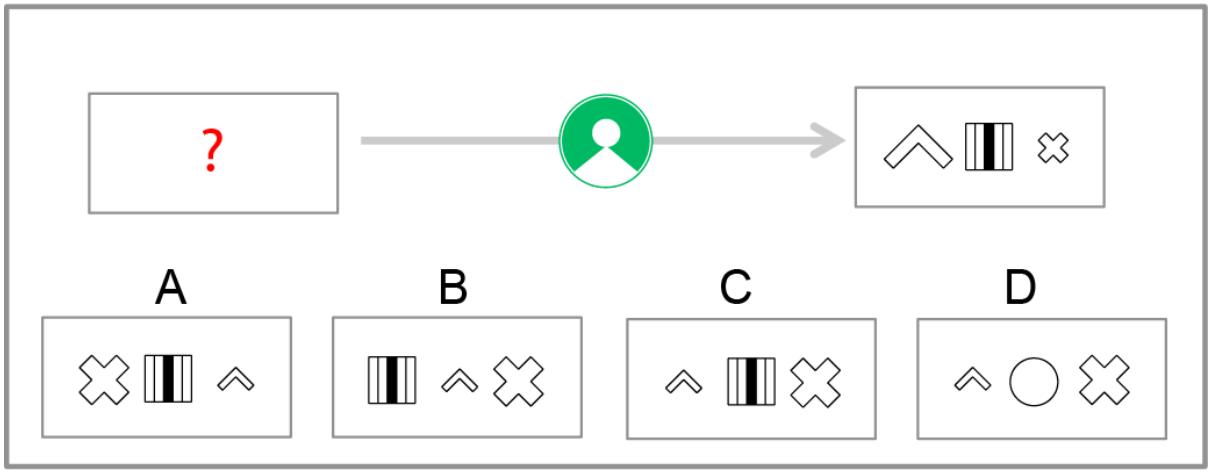

SOLUTION : A

For personal use only. Unauthorised copying or distribution in printed, electronic, or any other form in whole or in part, is prohibited without prior written permission from AssessmentDay.
PROTECTED BY COPYSCAPE DO NOT COPY

Q14

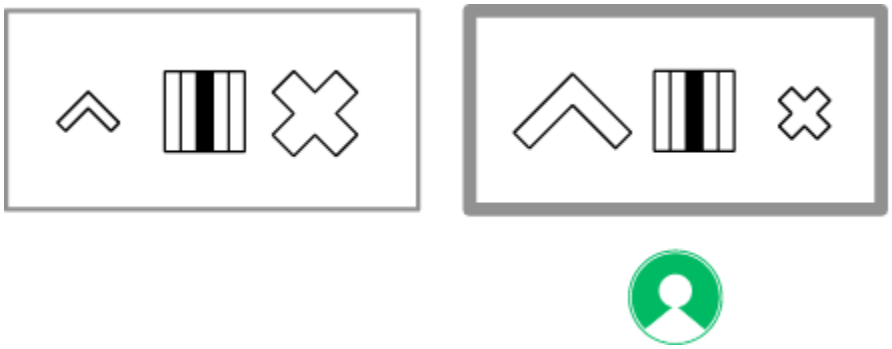

Which diagram replaces the question mark?

(A)
(B)
(C)
(D)

SOLUTION : C

For personal use only. Unauthorised copying or distribution in printed, electronic, or any other form in whole or in part, is prohibited without prior written permission from AssessmentDay.
PROTECTED BY COPYSCAPE DO NOT COPY

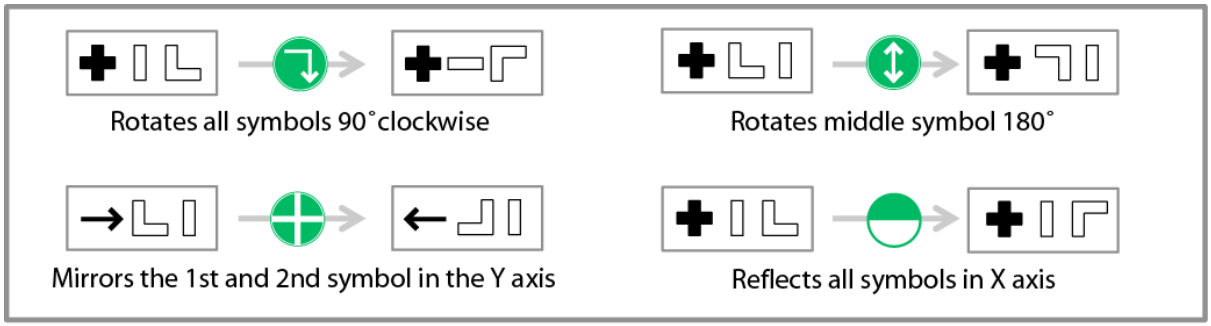

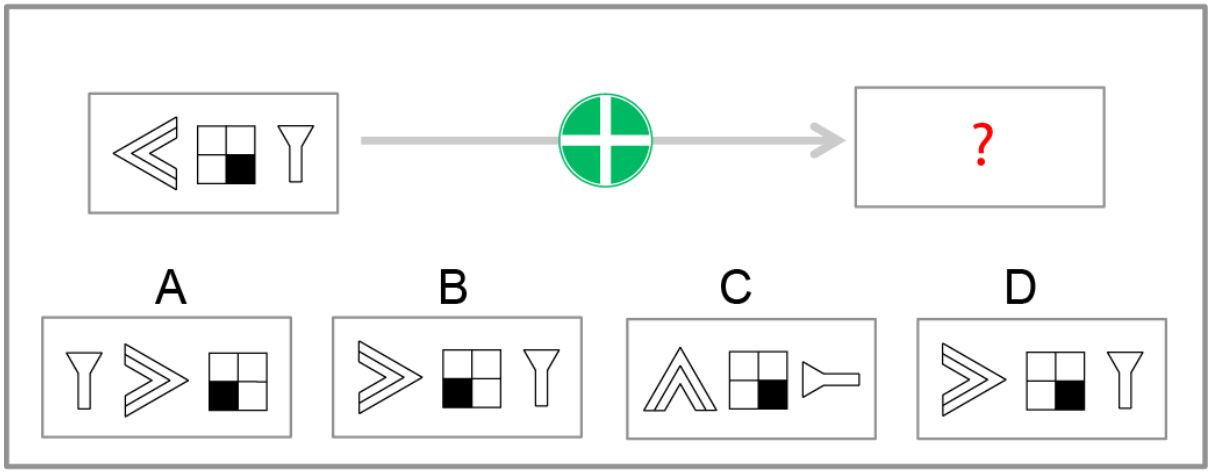

Q15

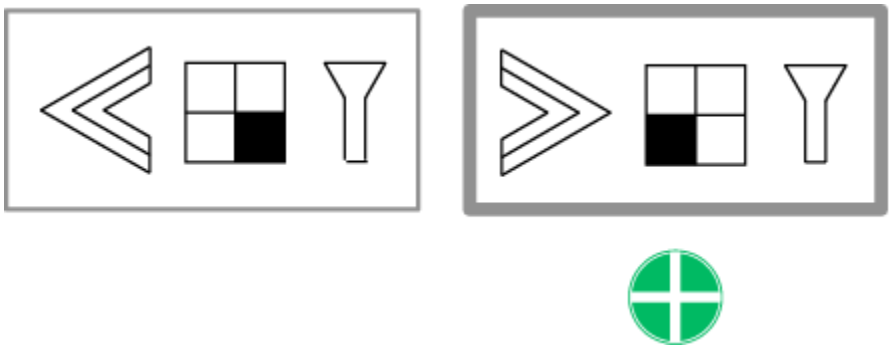

Which diagram replaces the question mark?

(A)
(B)
(C)
(D)

SOLUTION : B

For personal use only. Unauthorised copying or distribution in printed, electronic, or any other form in whole or in part, is prohibited without prior written permission from AssessmentDay.
PROTECTED BY COPYSCAPE DO NOT COPY

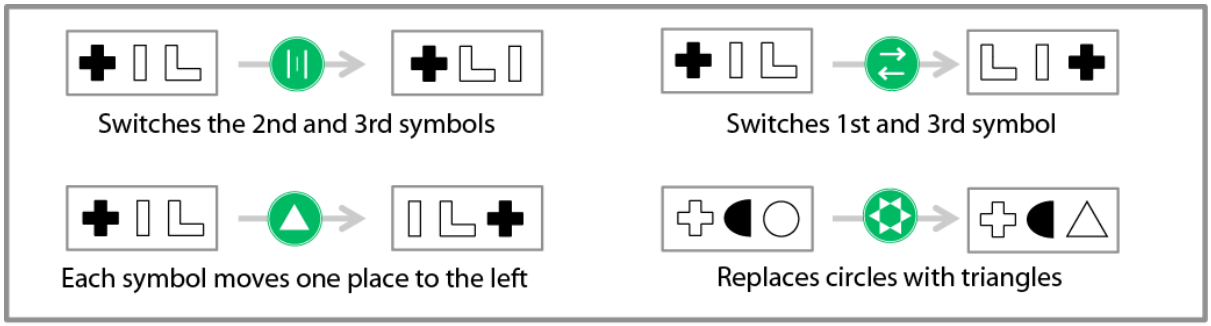

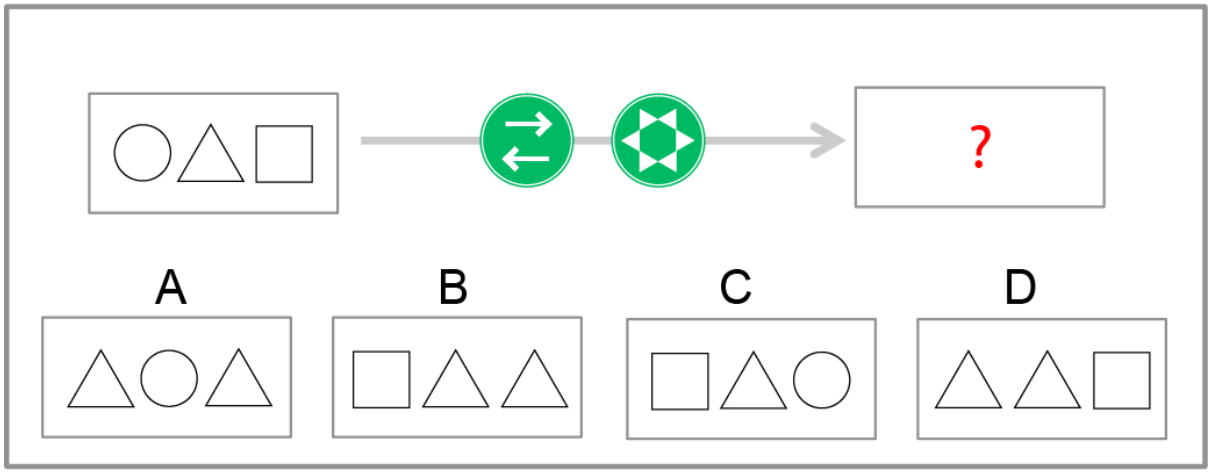

Q16

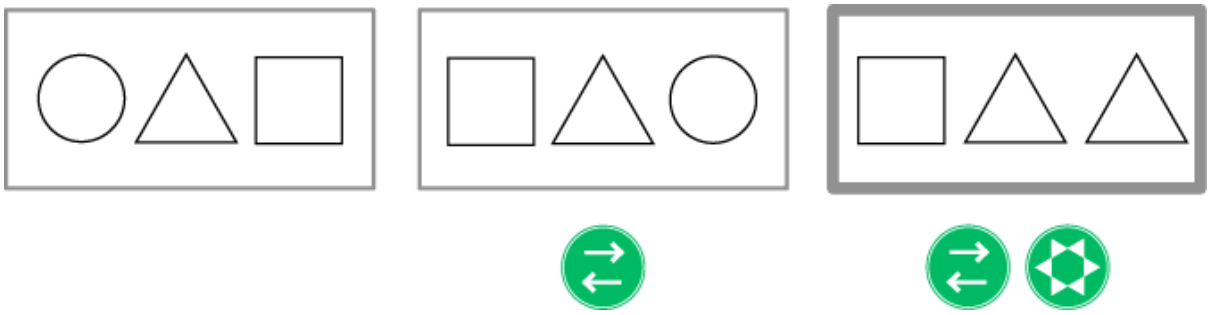

Which diagram replaces the question mark?

(A)
(B)
(C)
(D)

SOLUTION : B

For personal use only. Unauthorised copying or distribution in printed, electronic, or any other form in whole or in part, is prohibited without prior written permission from AssessmentDay.
PROTECTED BY COPYSCAPE DO NOT COPY

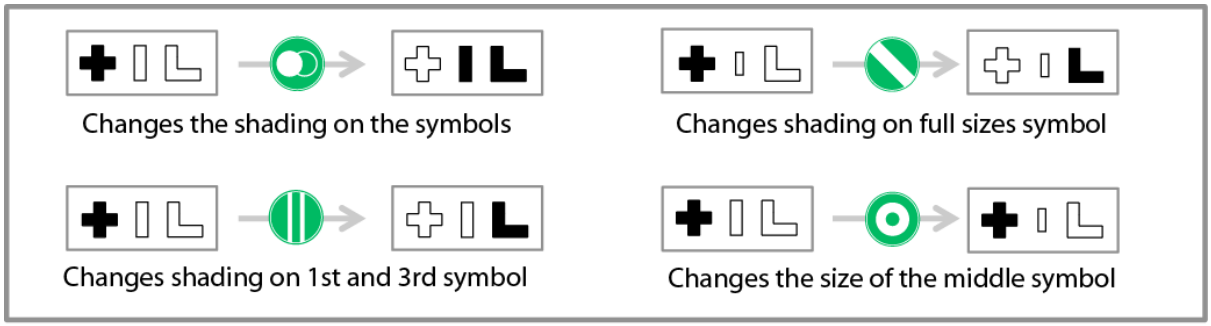

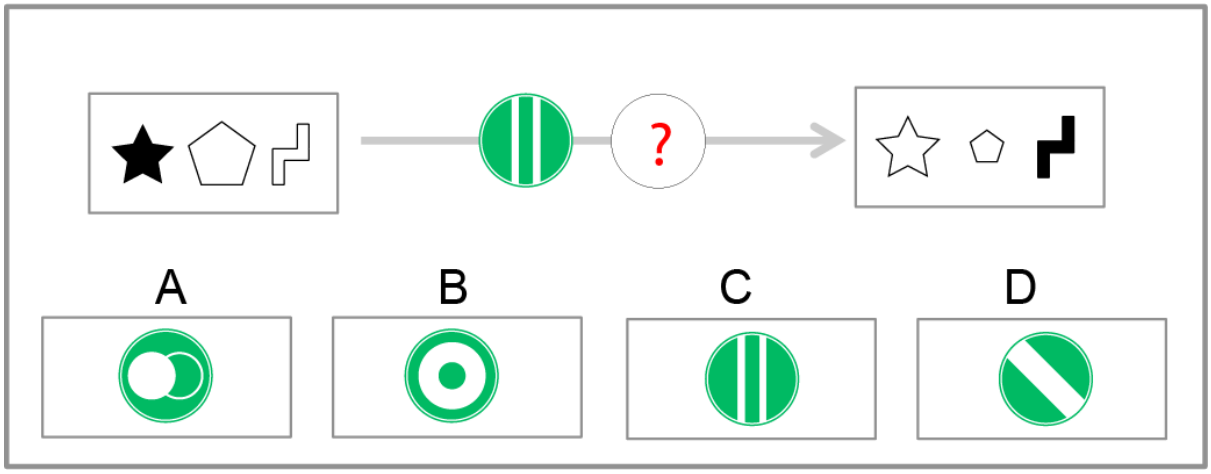

Q17

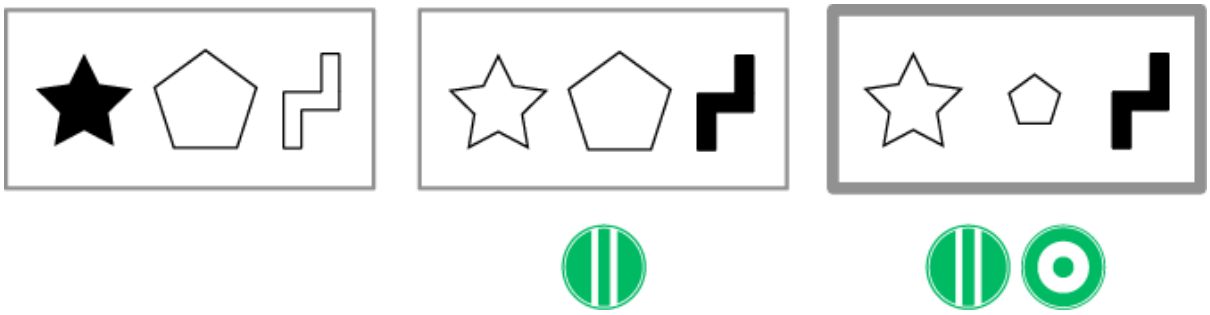

Which operator replaces the question mark?

(A)
(B)
(C)
(D)

SOLUTION : B

For personal use only. Unauthorised copying or distribution in printed, electronic, or any other form in whole or in part, is prohibited without prior written permission from AssessmentDay.
PROTECTED BY COPYSCAPE DO NOT COPY

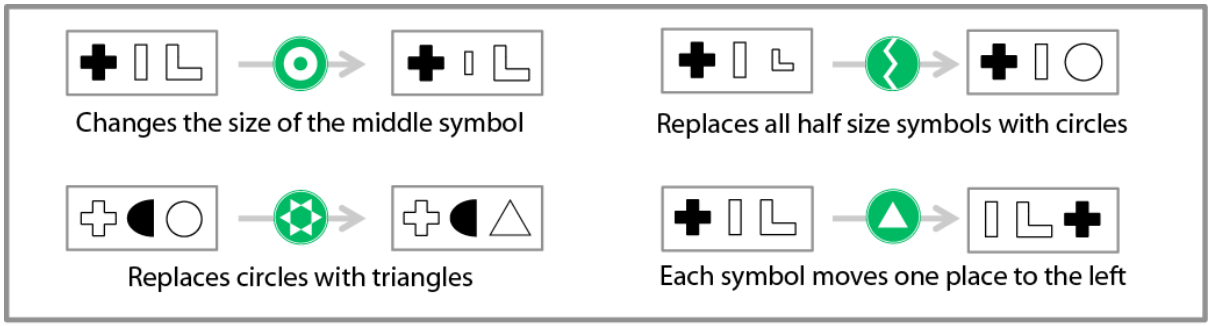

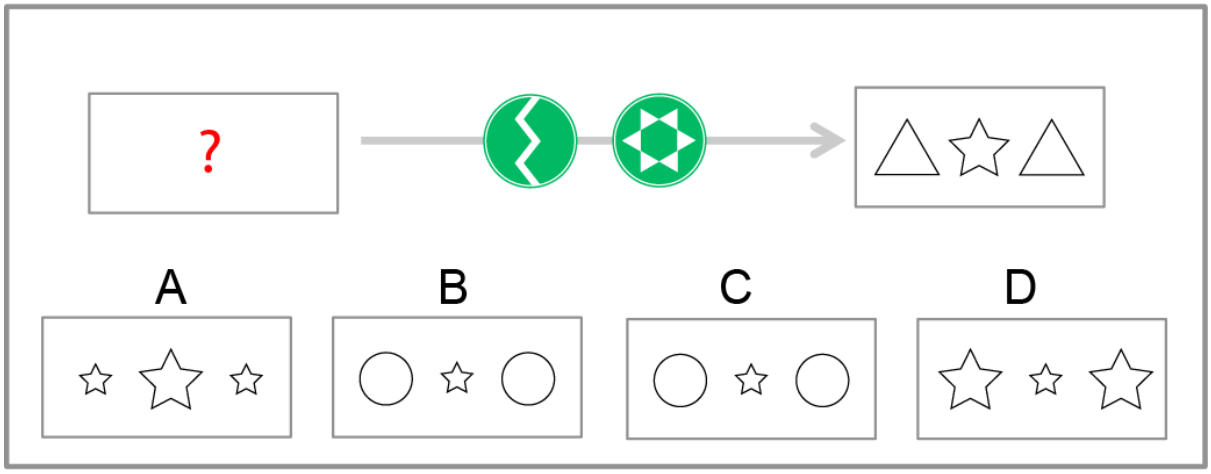

Q18

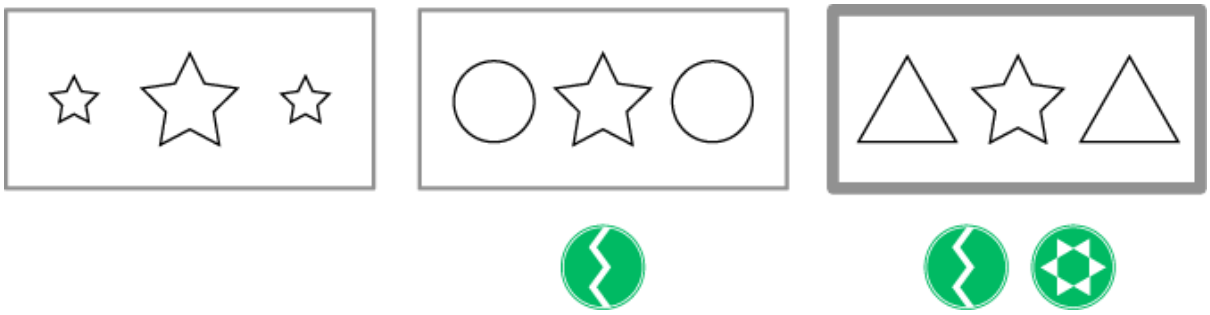

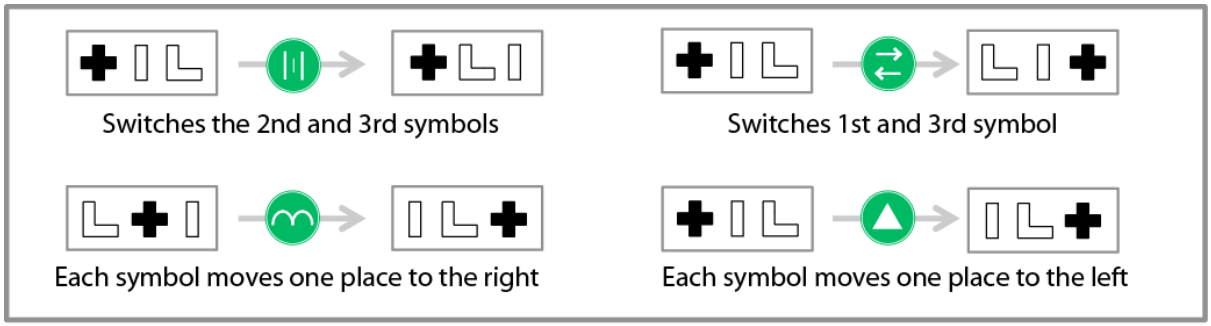

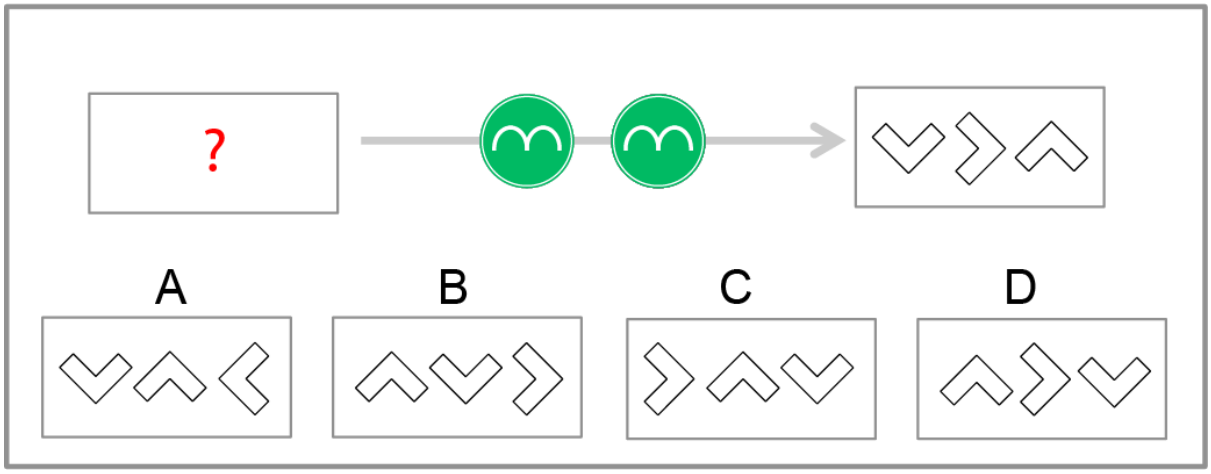

Which diagram replaces the question mark?

(A)
(B)
(C)
(D)

SOLUTION : A

For personal use only. Unauthorised copying or distribution in printed, electronic, or any other form in whole or in part, is prohibited without prior written permission from AssessmentDay.
PROTECTED BY COPYSCAPE DO NOT COPY

Q19

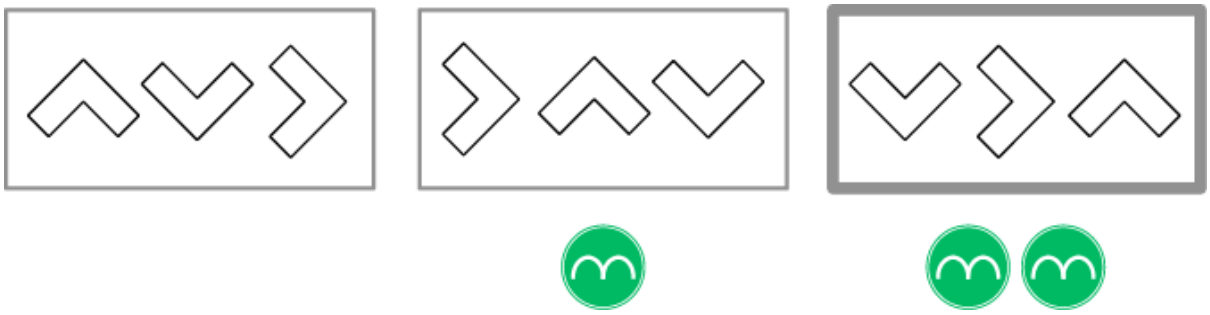

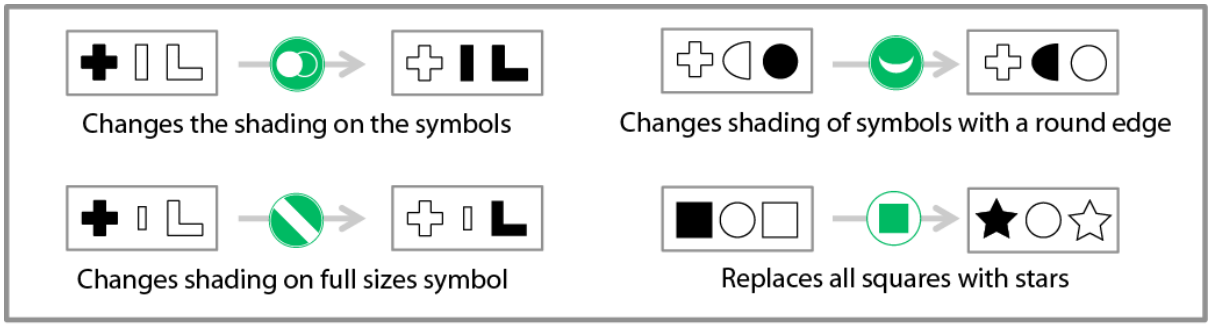

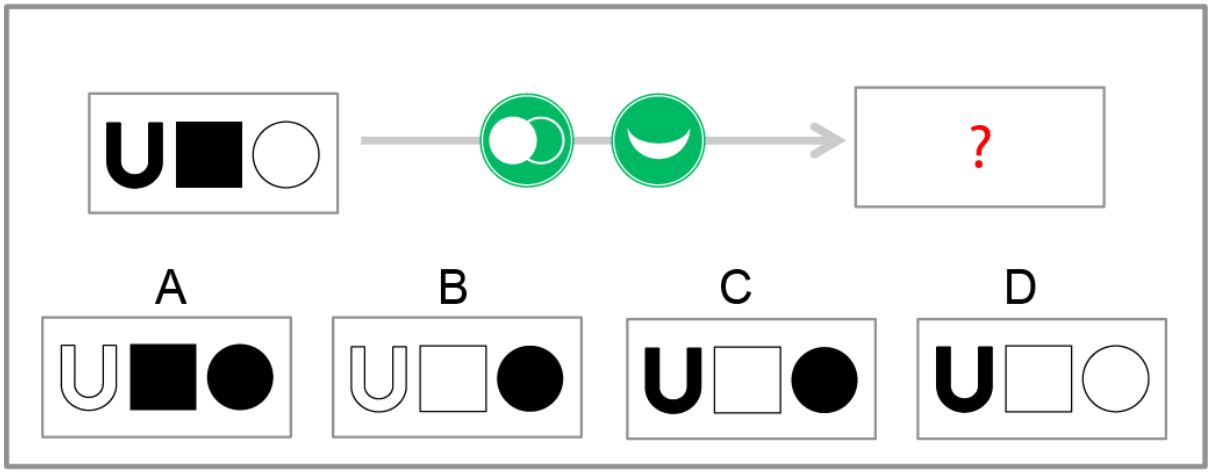

Which diagram replaces the question mark?

(A)
(B)
(C)
(D)

SOLUTION : B

For personal use only. Unauthorised copying or distribution in printed, electronic, or any other form in whole or in part, is prohibited without prior written permission from AssessmentDay.
PROTECTED BY COPYSCAPE DO NOT COPY

Q20

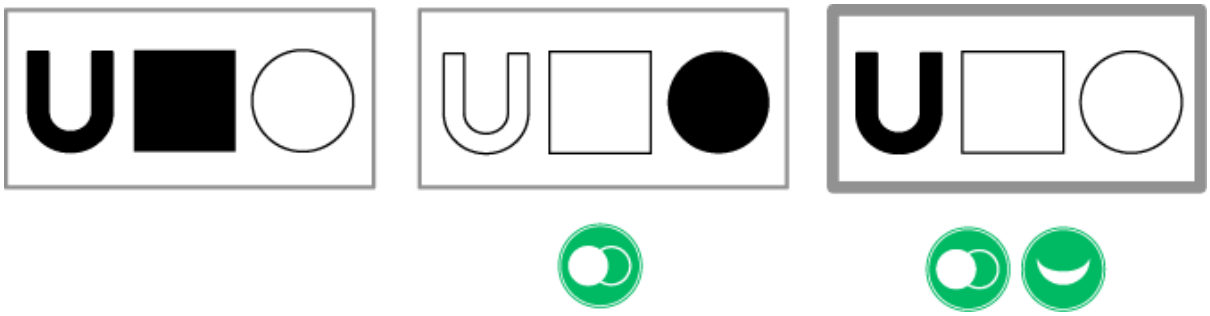

Which diagram replaces the question mark?

(A)
(B)
(C)
(D)

SOLUTION : D

For personal use only. Unauthorised copying or distribution in printed, electronic, or any other form in whole or in part, is prohibited without prior written permission from AssessmentDay.
PROTECTED BY COPYSCAPE DO NOT COPY